Road Signs Five

1)

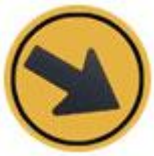

This sign tells motorists to:

[A] Proceed cautiously
[B] Keep left
[C] Keep right
[D] B and C

A B C D

---

2)

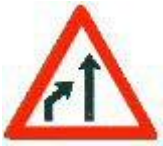

This sign warns motorists:

[A] A dual carriageway begins here
[B] A new lane begins here
[C] There are road works ahead
[D] The left lane ends here

A B C D

---

3)

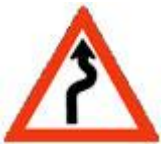

This sign warns motorists:

[A] Winding road ahead, first right, then left
[B] Winding road ahead, first left, then right
[C] Windy road ahead proceed cautiously
[D] Windy road ahead proceed at current speed

A B C D

---

4)

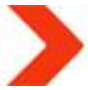

This sign warns motorists of:

[A] A sharp left turn
[B] A sharp right turn
[C] A gentle right turn
[D] A gentle left turn

A B C D

---

5)

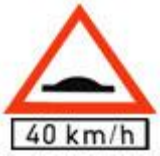

This sign warns motorists of:

[A] Obstructions in the road ahead travel at no more then 40 km per hour
[B] Speed bumps ahead travel at no more then 40 km per hour
[C] Uneven roadway ahead travel at no more then 40 km per hour
[D] All of the above

A B C D

---

6)

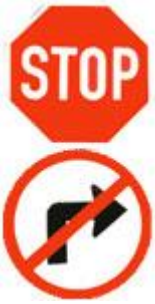

What does this sign illustrate to motorists:

[A] They should stop immediately
[B] They should not turn right or left

[C] They should stop immediately before proceeding right

[D] They should stop immediately and not turn right

A B C D

---

7)

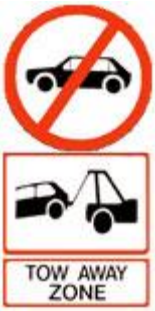

What does this sign illustrate to motorists:

[A] That they may park here if they have a permit
[B] They may have their vehicle towed-away if they park here

[C] They should not park their vehicle here

[D] None of the above

A B C D

---

8)

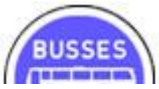

What does this sign illustrate:

[A] This area is reserved for busses
[B] You may only park here if you drive a bus
[C] Taxis & busses may park here
[D] A and B

A B C D

---

9)

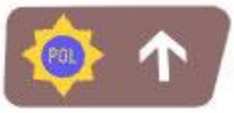

What does this sign illustrate:

[A] There is a police blockade ahead
[B] Only police may proceed ahead
[C] Only police and permit holders may proceed
[D] Police station coming up

A B C D

---

10)

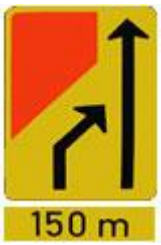

What does this sign illustrate:

[A] The right lane is coming to an end in 150m
[B] A highway is beginning in 150m
[C] The left lane is coming to an end in 150m
[D] None of the above

A B C D