Motor Cycles

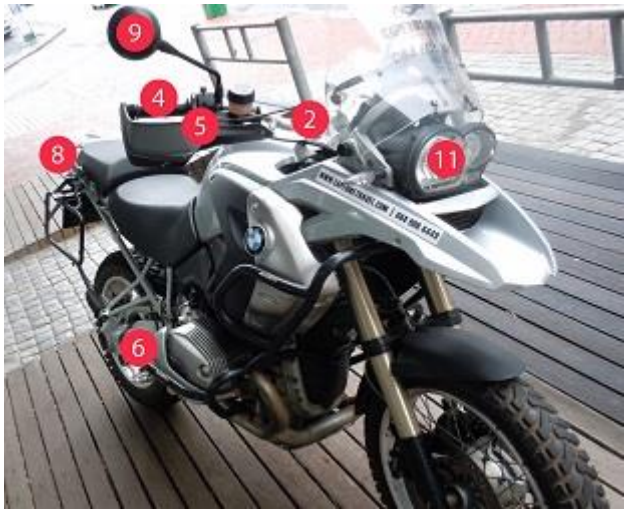

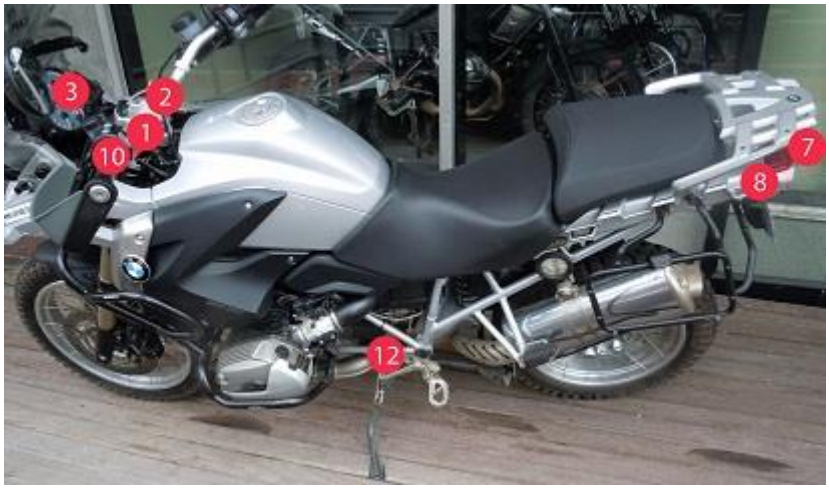

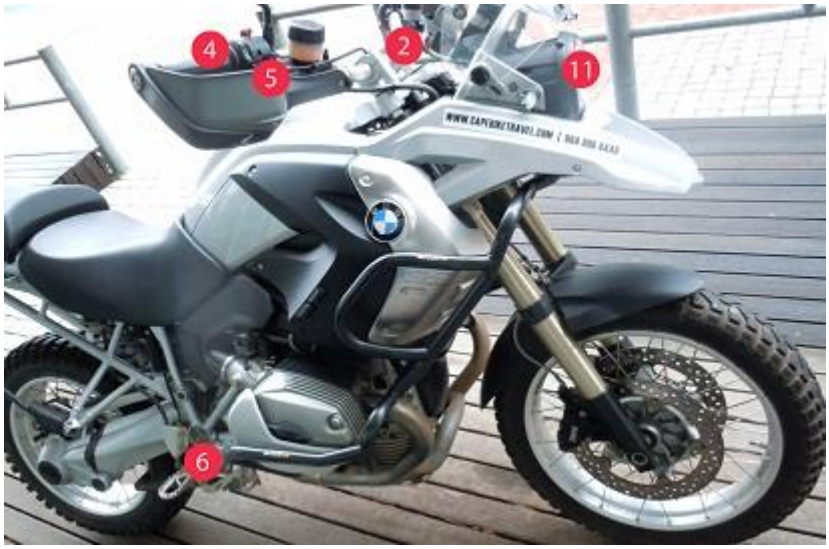

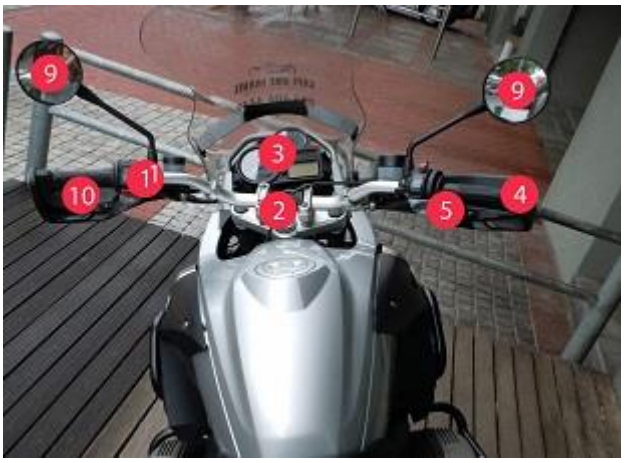

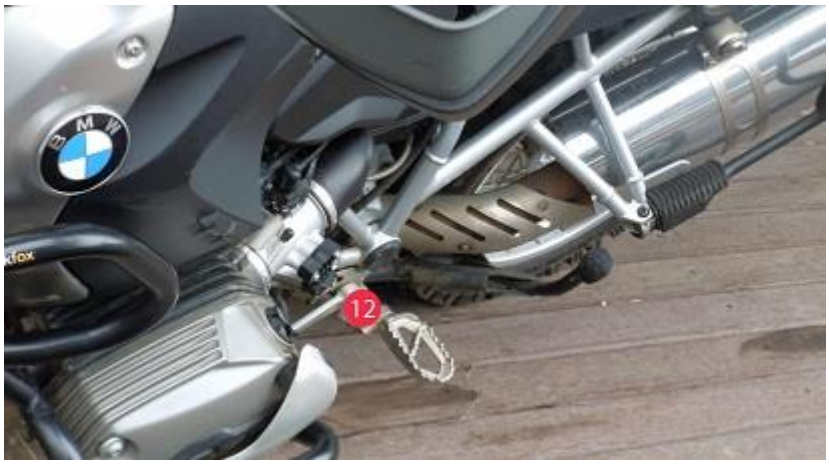

(1) Indicators	**(2) Handle Bar**	**(3) Speedo**
(4) Throttle (Accelerator)	**(5) Front Brake**	**(6) Rear Brake**
(7) Break Light	**(8) Indicator Light**	**(9) Mirrors**
(10) Clutch	**(11) Front Light**	**(12) Gear Pedal**

1) To turn a motorcycle in a desired direction which number would you use?

[A] 9
[B] 1
[C] 4
[D] 2

A B C D

2) Which is the most dangerous combination of controls to use?

[A] 10, 1 and 5
[B] 2 and 5
[C] 9,10,2 and 5
[D] 2 and 12

A B C D

---

3) To increase the speed of a motorcycle you use number?

[A] 5
[B] 1
[C] 10
[D] 4

A B C D

---

4) To stop the motorcycle you use numbers?

[A] 9 and 1
[B] 6 and 5
[C] 2 and 12
[D] 10 and 4

A B C D

---

5) If you are preparing to make a sharp turn which are the correct combination of controls to use?

[A] 9,10,1,12,5 and 2
[B] 10,1,12 and 2
[C] 9,10,1,12,6,4,5 and 2
[D] 2,12 and 6

A B C D

---

6) Which one of the following motorcycle engine sizes is the smallest capacity allowed on the freeway?

ie: an engine capacity less then the correct option would not be allowed on the freeway.

[A] 150 cc
[B] 250 cc
[C] 50 cc
[D] 125 cc

A B C D

---

7) To indicate to other motorists a new direction which you would like to take use number? ie: turn...

[A] 1
[B] 10
[C] 2
[D] 9

A B C D

---

8) Which of the following is a holder of learners licence allowed to do?

[A] Ride with one hand on the handle bar
[B] Lift a passenger on a 50 cc motorcycle
[C] Lift a passenger on a 125 cc motorcycle
[D] None of the above

A B C D

---

9) You are permitted to tow another motorcycle when?

[A] It is an emergency
[B] You are instructed to do so by a traffic officer
[C] Never
[D] The motorcycle been towed has functioning brakes

A B C D

---

10) Which rule best relates to motorcycles and number plates?

[A] You must have at least one plate at the back
[B] You must have at least one plate at the front
[C] You must have at least one plate at the back and front
[D] All of the above

A B C D

---

11) To change gears on a motorcycle which combination of controls should be used?

[A] 10 and 5
[B] 1 and 2
[C] 10 and 12
[D] 12 and 5

A B C D

---

12) When traveling on a motorcycle or motor-tricycle, which of the following would be considered incorrect?

[A] Carrying three persons in a sidecar
[B] Riding next to another motorcycle in a one-way street
[C] Traveling without your licence on your persons
[D] All of the above

A B C D

---

13) The holder of a motorcycle learner's licence may carry passengers?

[A] In an emergency

[B] If the motorcycle has an engine capacity of less than 100 cc
[C] If traveling a short distance
[D] In No case

A B C D

---

14) To brake slowly use control number?

[A] 1
[B] 9
[C] 6
[D] 5

A B C D

---

15) For an emergency stop use control numbers?

[A] 10,6 and 5
[B] 10,6 and 4
[C] 10,6 and 2
[D] 9,1 and 6

A B C D

Extra Q & A's

Q The distance it takes the driver of a Motor Cycle to stop it is..
Ans longer on a wet road, longer if the vehicle is loaded, longer if the vehicle is traveling fast

Q To turn you must use number..
Ans 2

Q When is it an offence when you are the holder of a Learners Licence for a Motorcycle
Ans To keep only one hand on the handlebars

Q Your motorcycle must have..
Ans 1 Licence plate at the rear only

Q When you ride your motorcycle you are not allowed to..

Ans Have one wheel of the motorcycle off the ground

Q You violate the traffic law if you ride your Motor cycle or motor Tricycle...
Ans With a side car while seating is available in the side car

Q

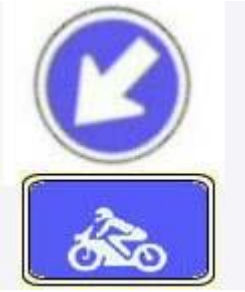

This sign shows motorcycle riders that:
Ans They must ride to the left of this sign

Q

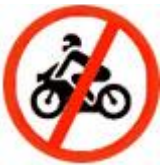

When you see this sign:
Ans You may not ride there

Q

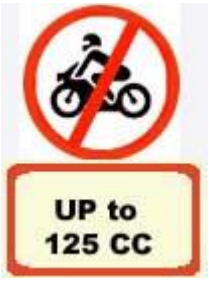

This sign prohibits:
Ans Motorcycles with an engine capacity of 125cc & less to be there

Q

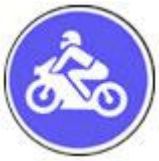

If you see this sign:
Ans You must ride there

Q

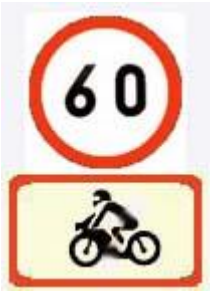

This sign shows you that:
Ans The speed limit for you is 60 km/h